Bar Models 1

Name: _____

Teacher: _____

1 Work out the missing values.

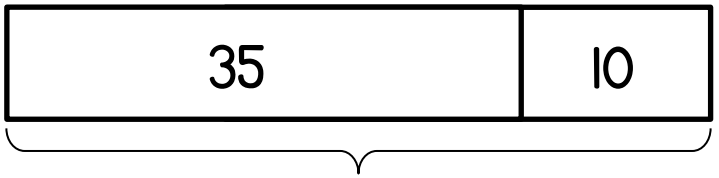

.....

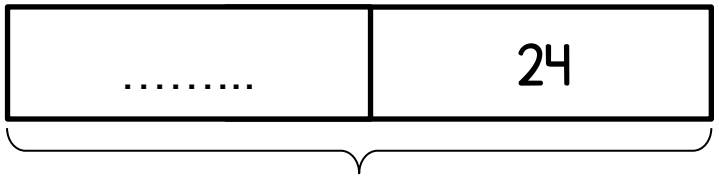

58

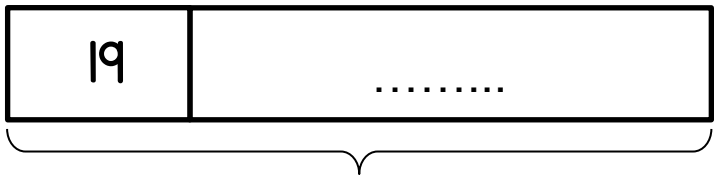

80

2

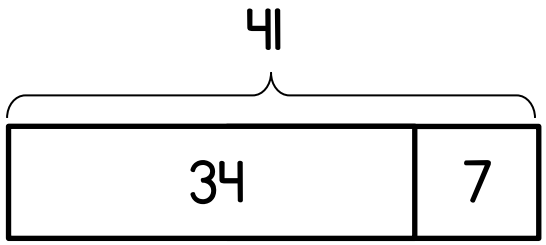

Use the diagram to complete the number sentences.

..... + ... = ...

..... + ... = ...

..... – ..... = ...

..... – ..... = ...

3

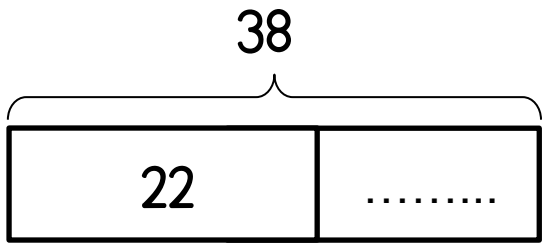

Complete all the missing values.

22 + ... = 38

..... + ... = ...

..... – ..... = ...

..... – ..... = ...

4 Draw a bar model for 20 + 50 = 70

5

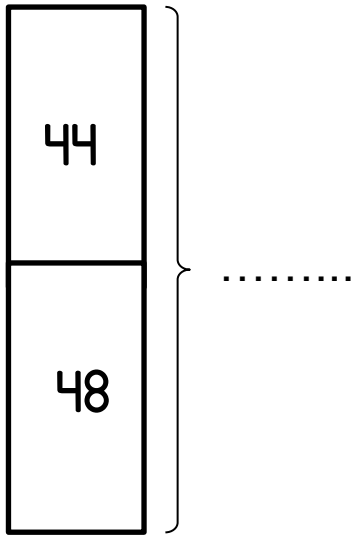

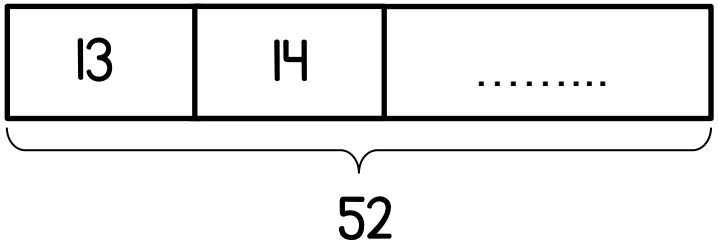

Work out the missing values.

6

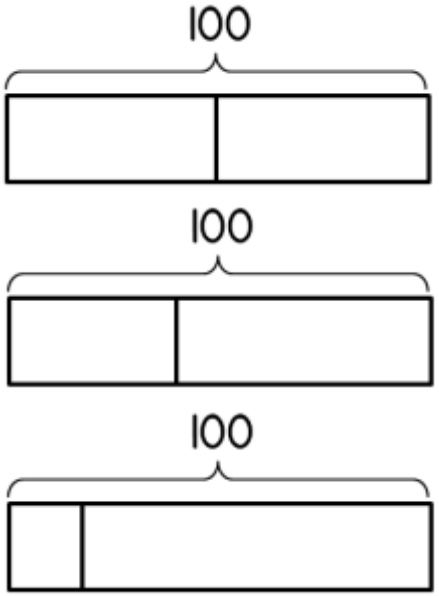

Match the diagram to the number sentence.

50 + 50 = 100

15 + 85 = 100

40 + 60 = 100

7

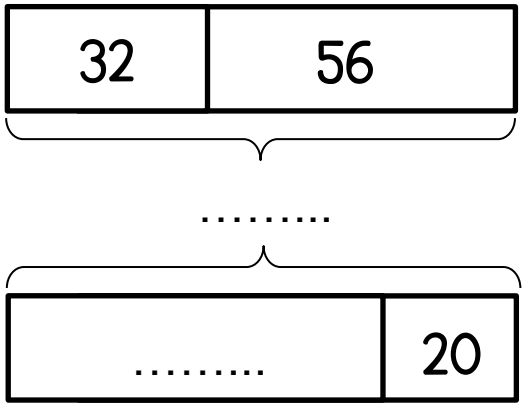

Work out the missing values.